MORE OR LESS?

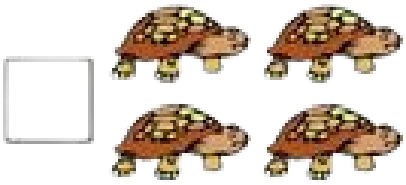

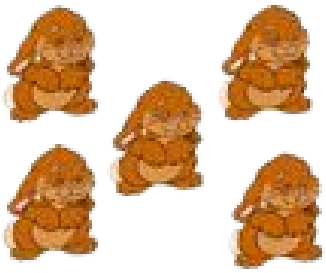

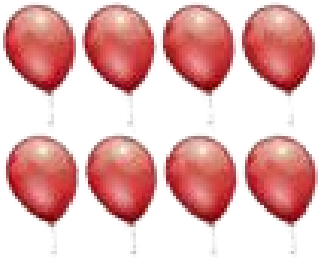

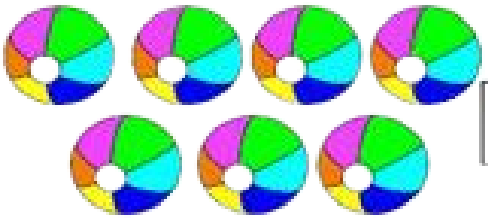

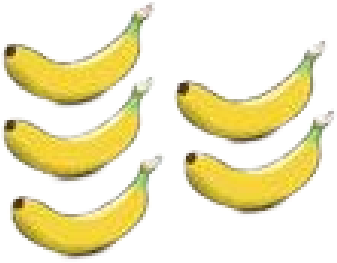

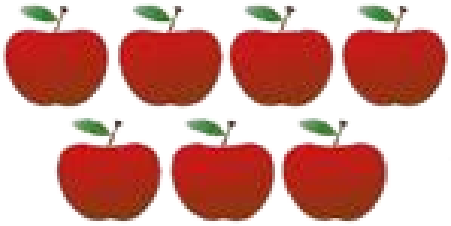

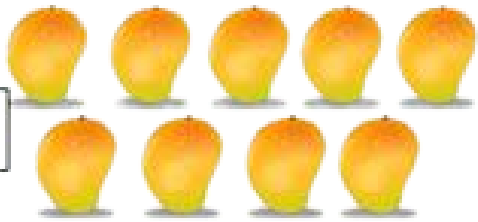

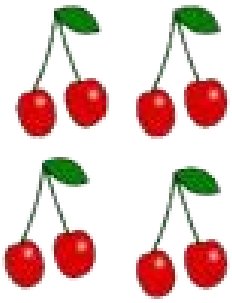

Tick (✓) The Group Which Has More Numbers Of Objects

Prodigy Creekside
BIG IDEAS FOR LITTLE MINDS

MORE OR LESS?

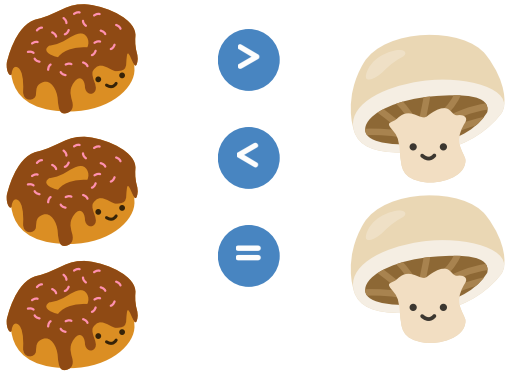

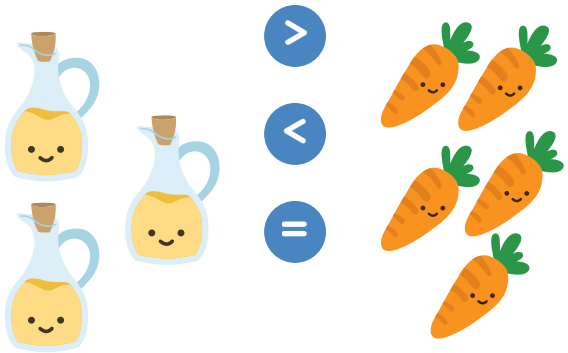

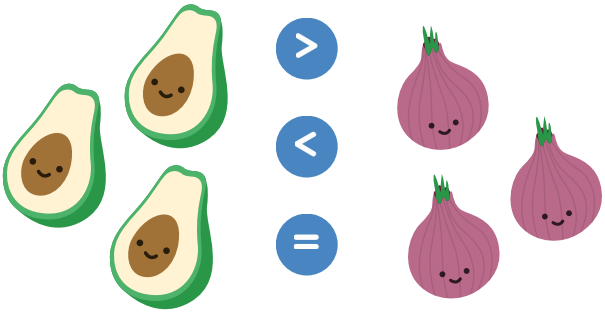

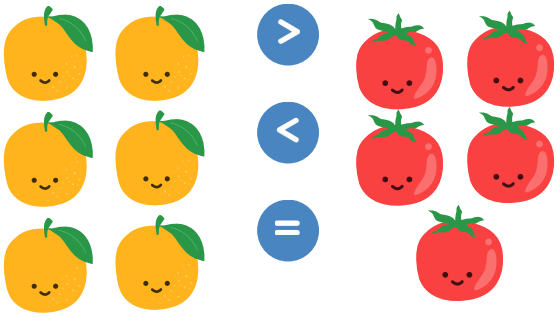

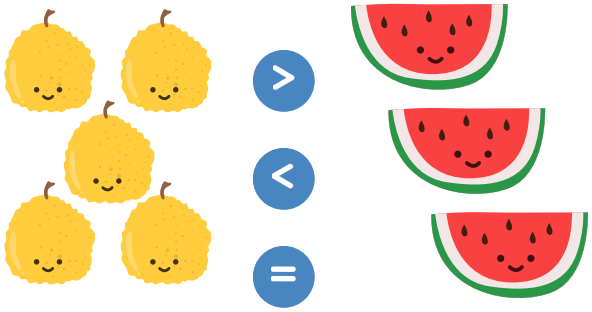

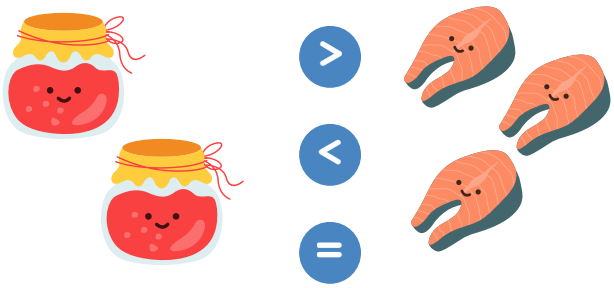

Compare the group in each row and circle the correct sign in the middle!

> More than < Less than = Equal to

Prodigy Creekside
BIG IDEAS FOR LITTLE MINDS

MORE OR LESS?

Count the number of fruits then write the correct number on the circle. Compare the two numbers on the circle then choose more or less to complete the sentences.

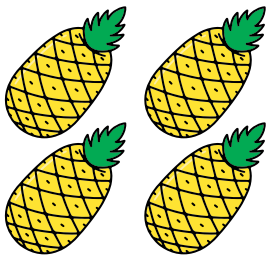

is more / less than

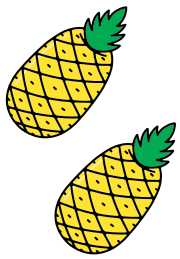

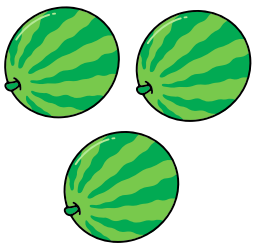

is more / less than

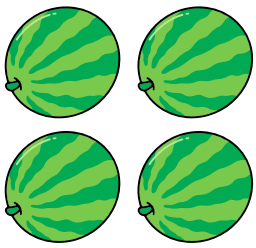

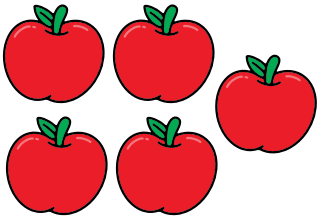

is more / less than

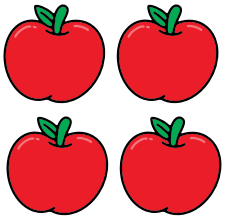

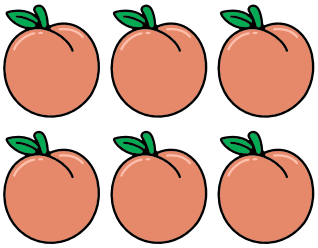

is more / less than

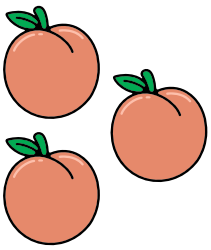

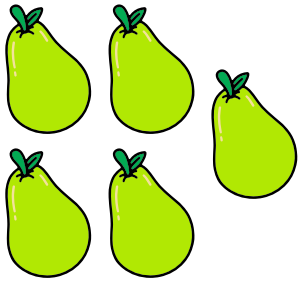

is more / less than

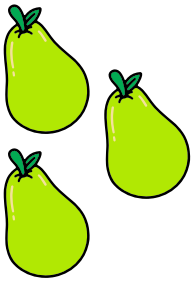

Prodigy Creekside
BIG IDEAS FOR LITTLE MINDS

MORE OR LESS?

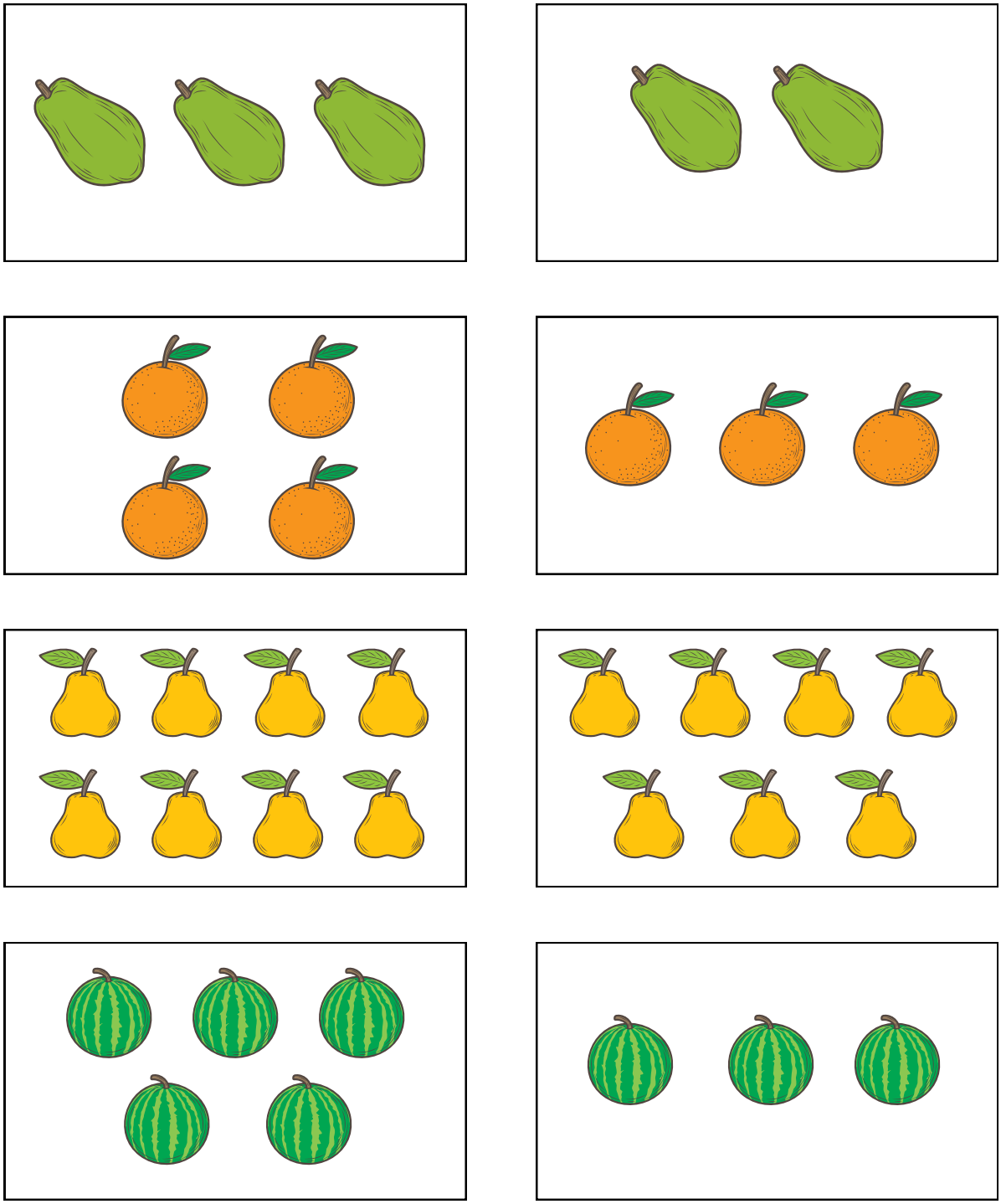

Circle the group which has more number of objects.

Prodigy Creekside
BIG IDEAS FOR LITTLE MINDS

MORE OR LESS?

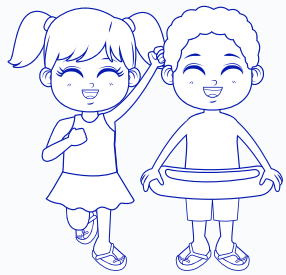

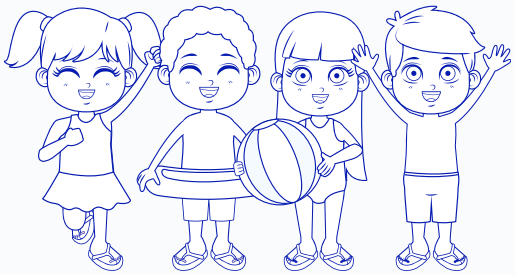

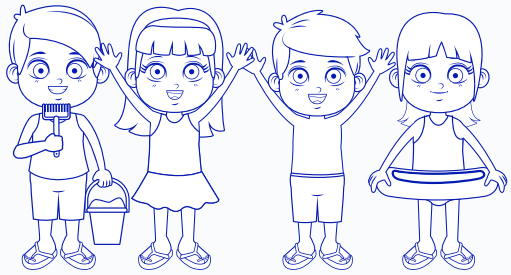

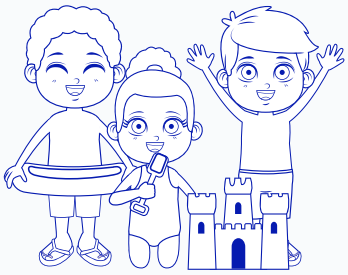

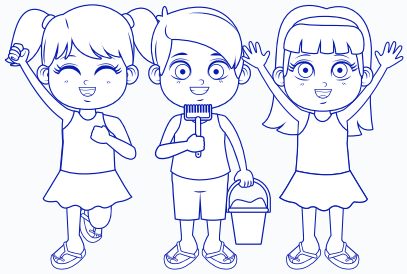

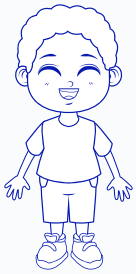

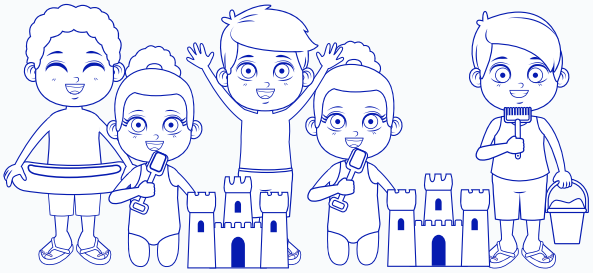

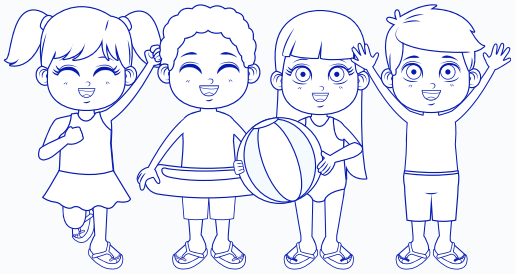

Color or circle the group that has MORE children .
Enjoy this fun counting activity.

Prodigy Creekside
BIG IDEAS FOR LITTLE MINDS

ONE MORE AND ONE LESS

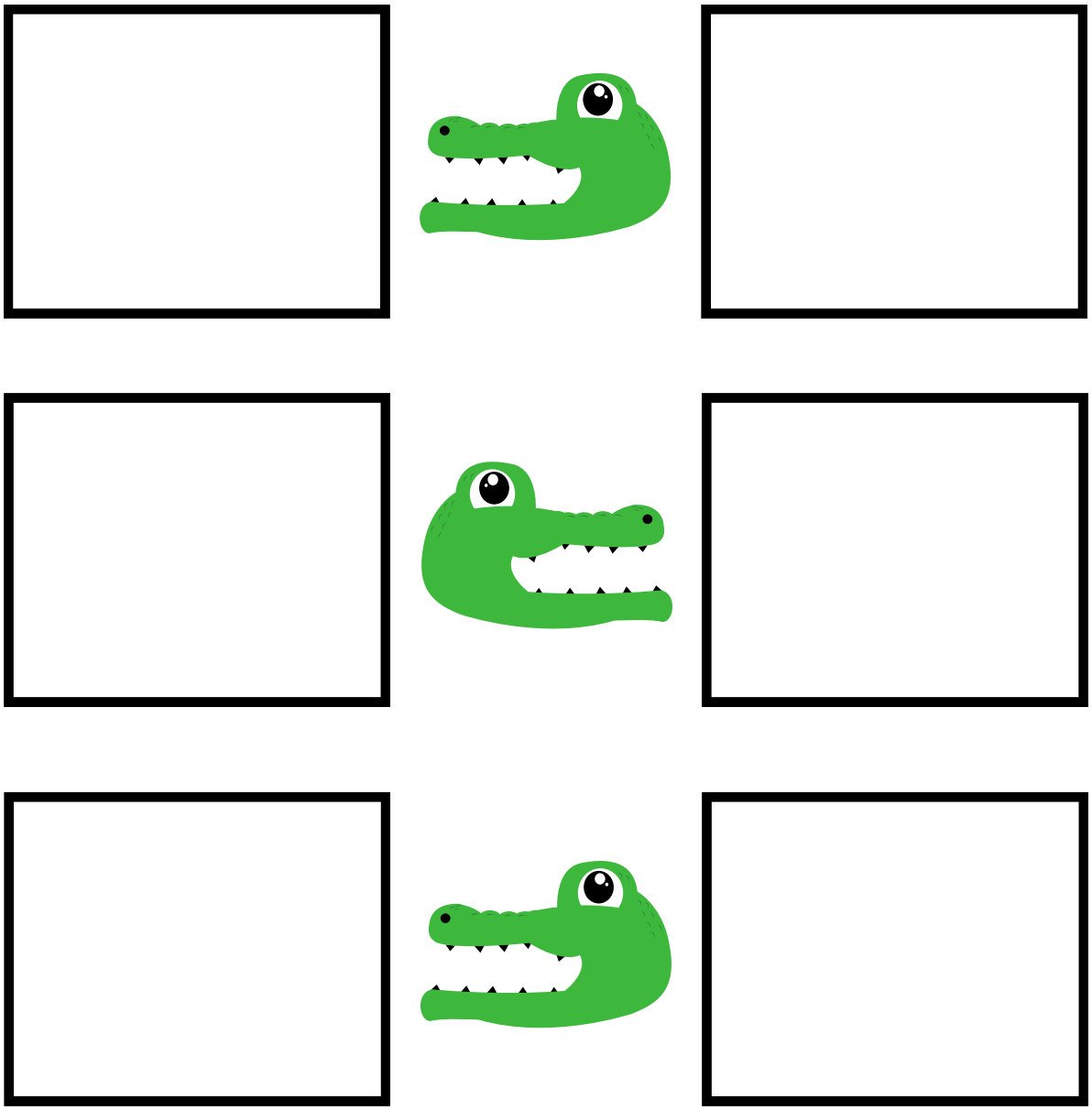

The hungry alligator is ready for some snacks! Draw some snacks in the boxes to help the alligator see which one has more and less. Remember, the alligator always eats the greatest number of snacks!

HUNGRY ALLIGATOR

Prodigy Creekside
BIG IDEAS FOR LITTLE MINDS

MORE OR LESS?

Write the number less than and more than the number shown

Less Than		More Than
_____	10	_____
_____	14	_____
_____	7	_____
_____	19	_____
_____	12	_____
_____	9	_____

Prodigy Creekside
BIG IDEAS FOR LITTLE MINDS

MORE OR LESS?

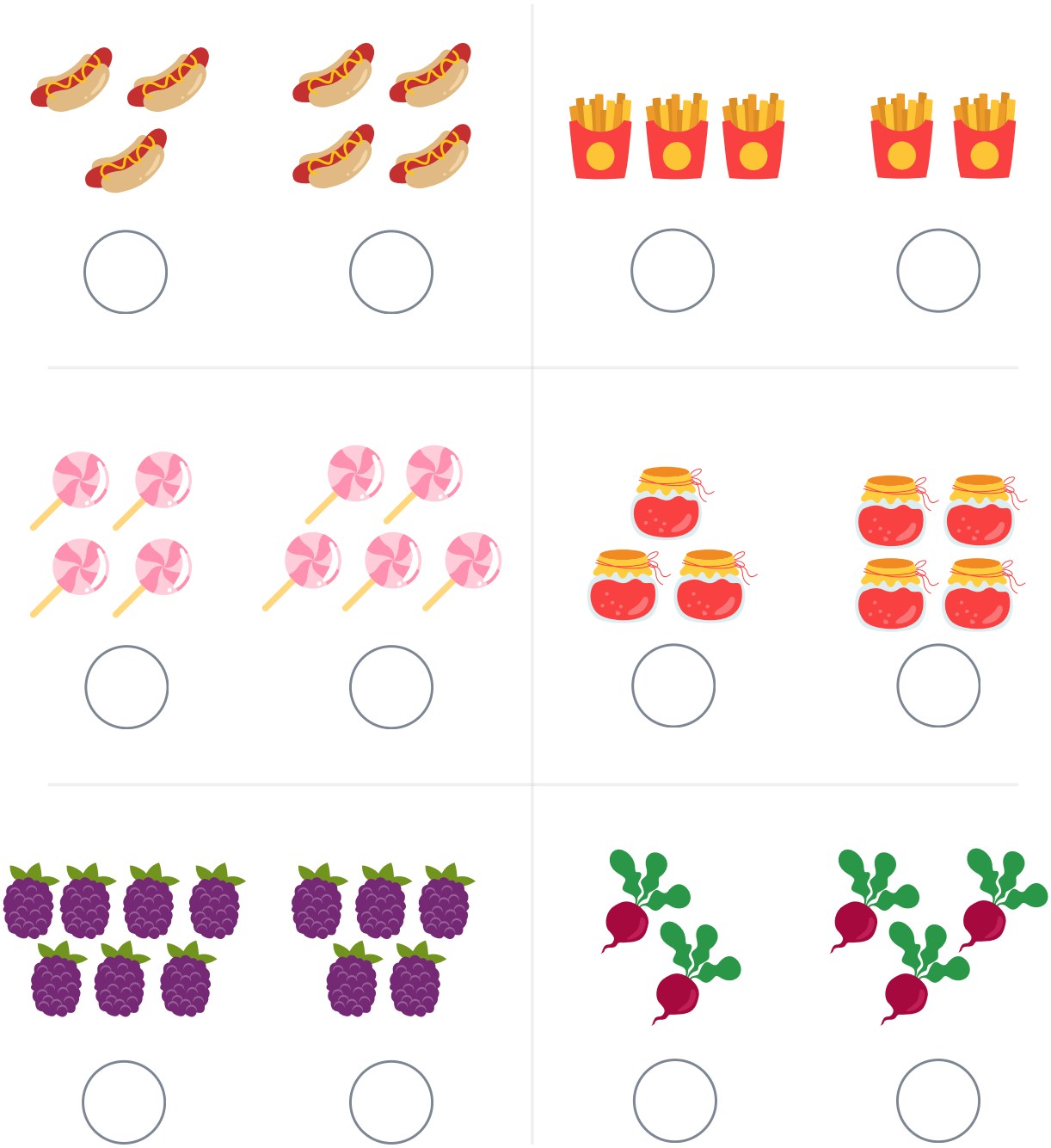

Count the Foods in each box. Put a checkmark on the circle which has more Foods.

WHICH HAS MORE FOOD?

Prodigy Creekside
BIG IDEAS FOR LITTLE MINDS

MORE OR LESS?

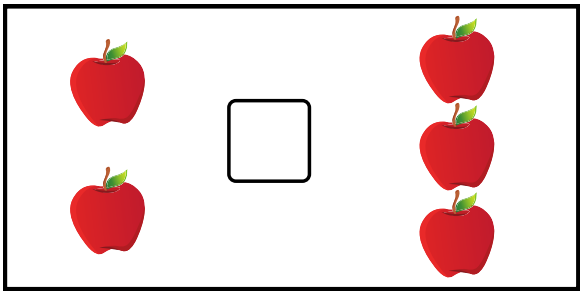

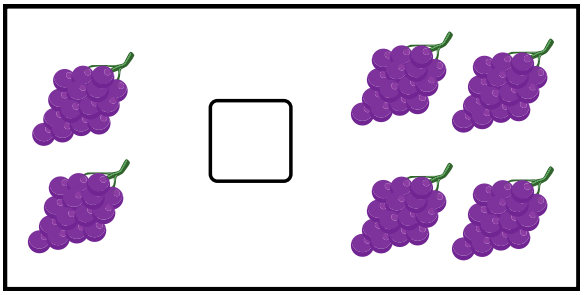

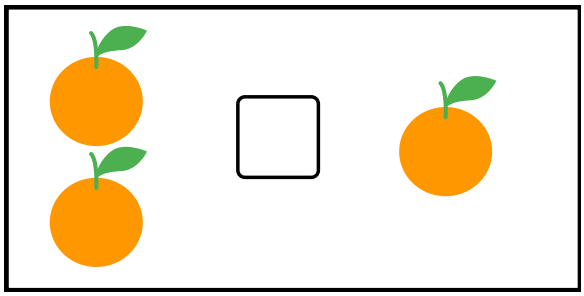

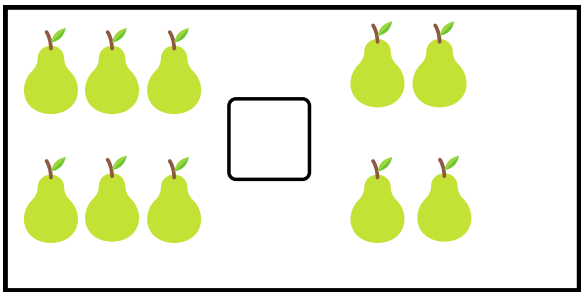

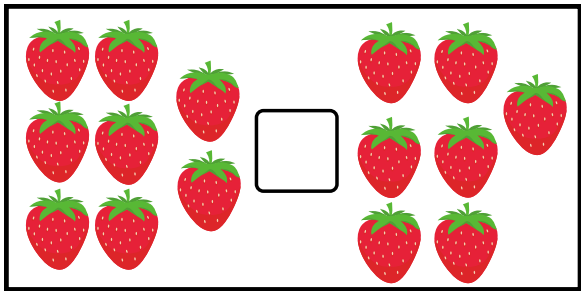

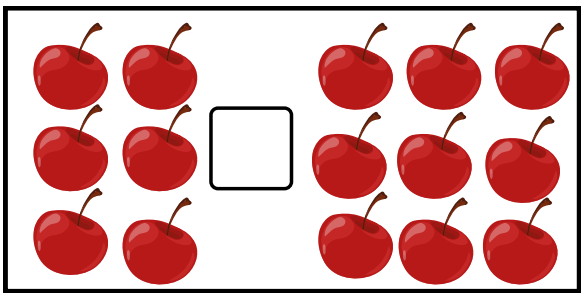

Write the symbol < or > base from the pictures.

Prodigy Creekside
BIG IDEAS FOR LITTLE MINDS

MORE OR LESS?

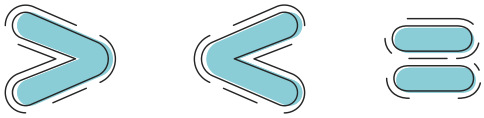

Count the objects in each box. Then, draw the correct symbol in the middle box to show which number is less than, greater than, or equal to the other number. The first one has been done for you.

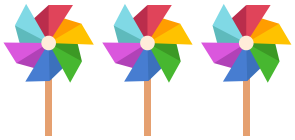 3	<	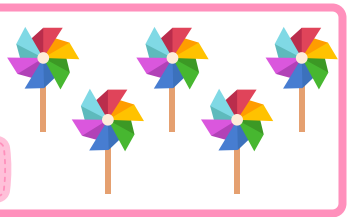 5
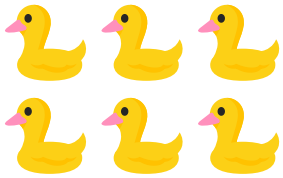 ...	...	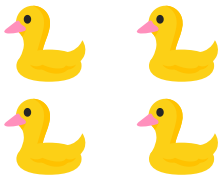 ...
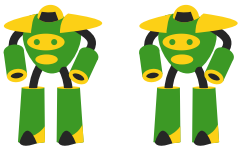 ...	...	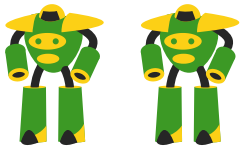 ...
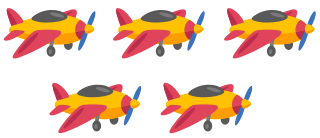 ...	...	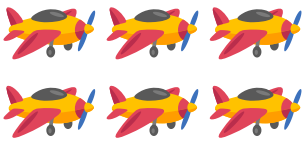 ...
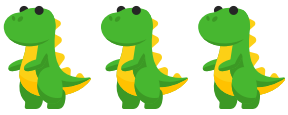 ...	...	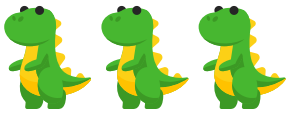 ...

Prodigy Creekside
BIG IDEAS FOR LITTLE MINDS